© 2014 PrimaryClass.co.uk

Name _____ Date _____

Fractions and Decimals Assessment

Indicators	
Determines if parts of a whole collection of objects are equal.	
Models and describes half and a quarter of an object and a collection of objects.	
Uses ½ and ¼ notation accurately.	

1.

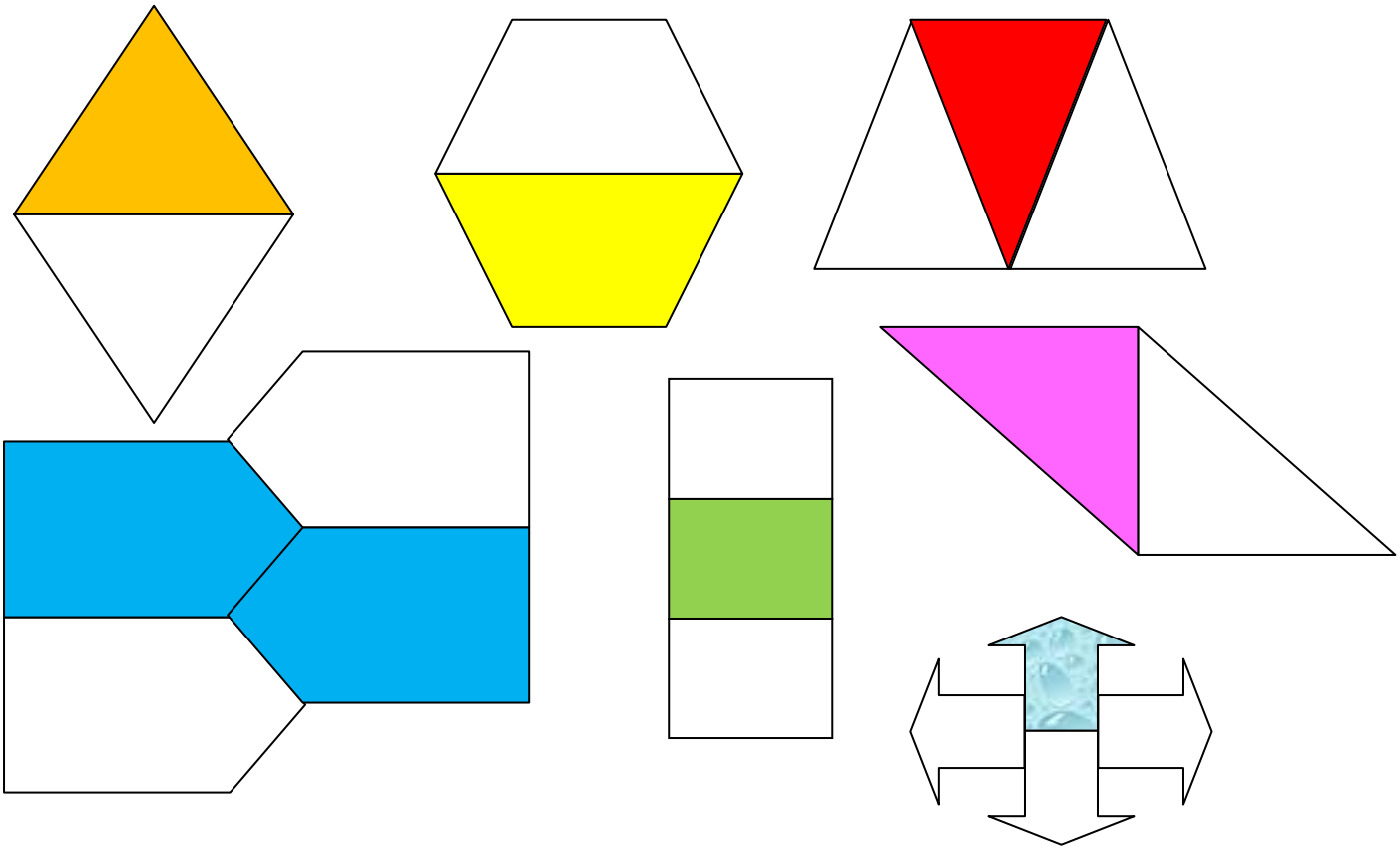

Circle the shapes that show one-half.

2.

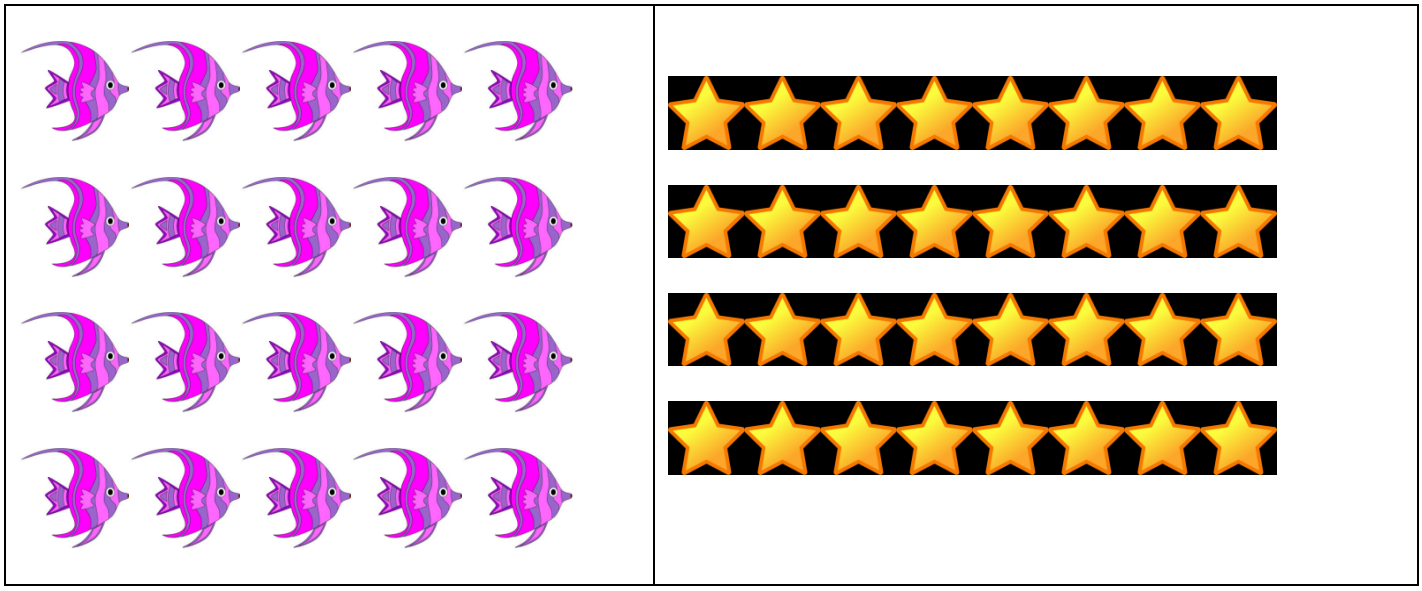

Put a circle around ¼ of each group.

© 2014 PrimaryClass.co.uk

3.

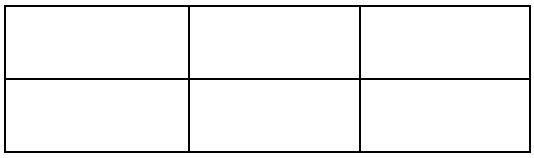

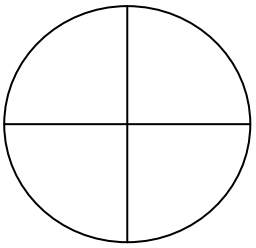

Colour ½ of each shape.

4.

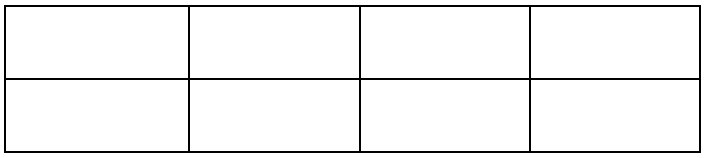

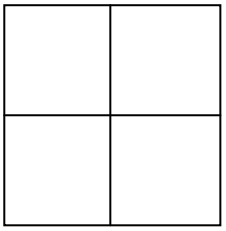

Colour ¼ of each shape.

5. ***Complete the sentence. Draw dots to help.***

a. One half is 6 so the total is _____.	b. One half is 9 so the total is _____.
c. One-quarter is 4 so the total is _____.	d. One-quarter is 2 so the total is _____.

© 2014 PrimaryClass.co.uk

6. **Colour** one half of this shape.

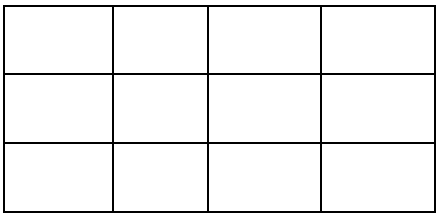

Show 2 other ways of colouring ½ of the shape. Each way must be different.

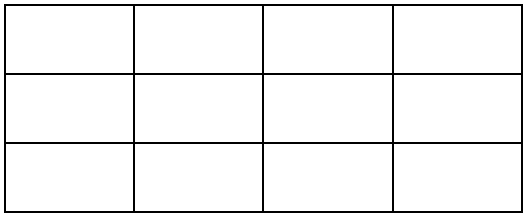

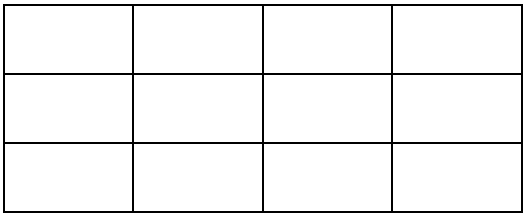

7.

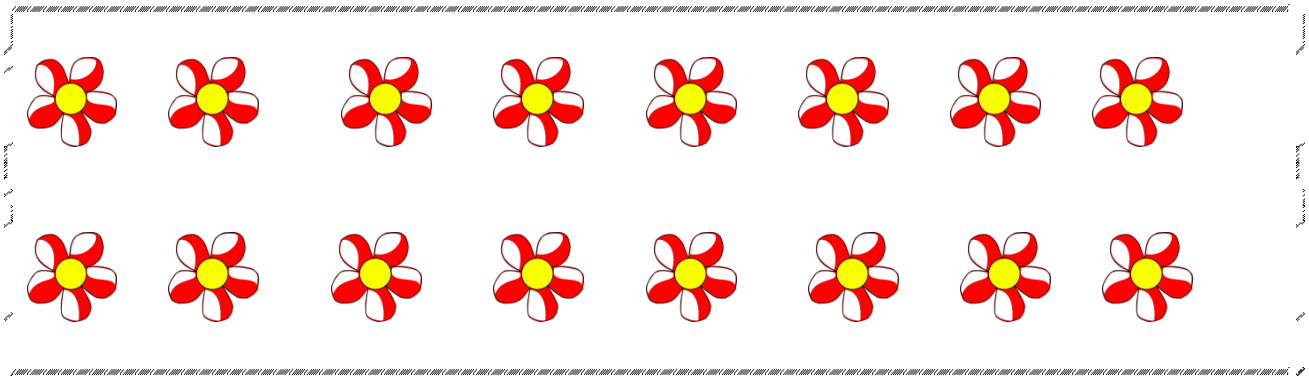

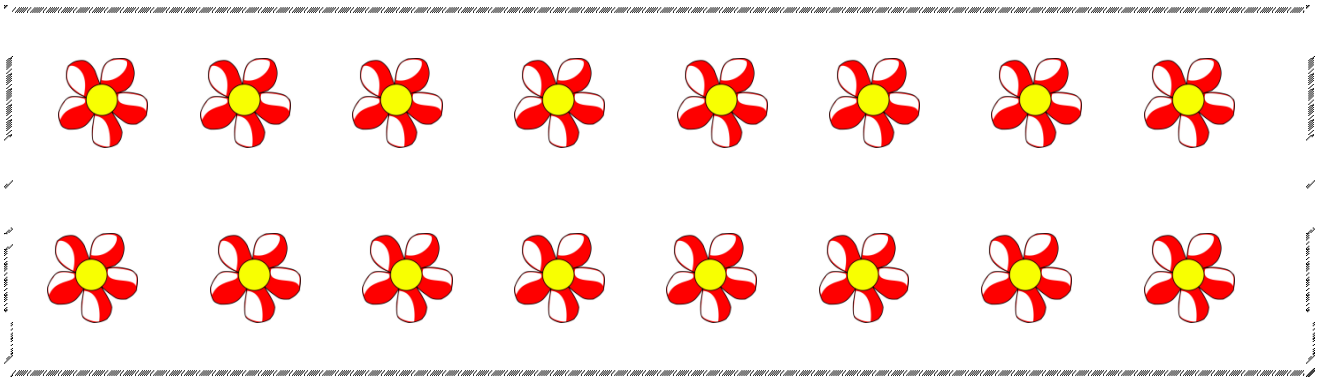

Show 2 ways of making ¼ of the group.
Each way must be different.