(C) 2012 PrimaryClass.co.uk

Which is False?

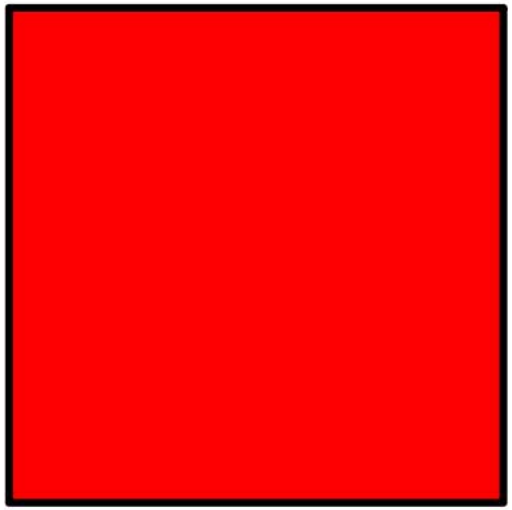

A: A Quadrilateral

B: 4 right angles

C: 1 line of symmetry

(C) 2012 PrimaryClass.co.uk

Which is False?

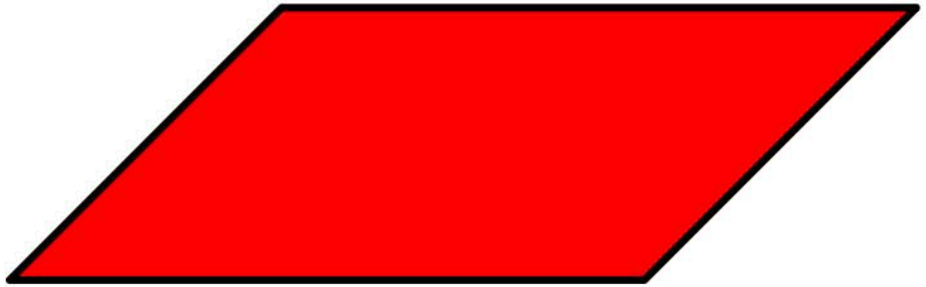

A: 1 pair of parallel lines

B: opposite angles are equal

C: A quadrilateral

(C) 2012 PrimaryClass.co.uk

Which is False?

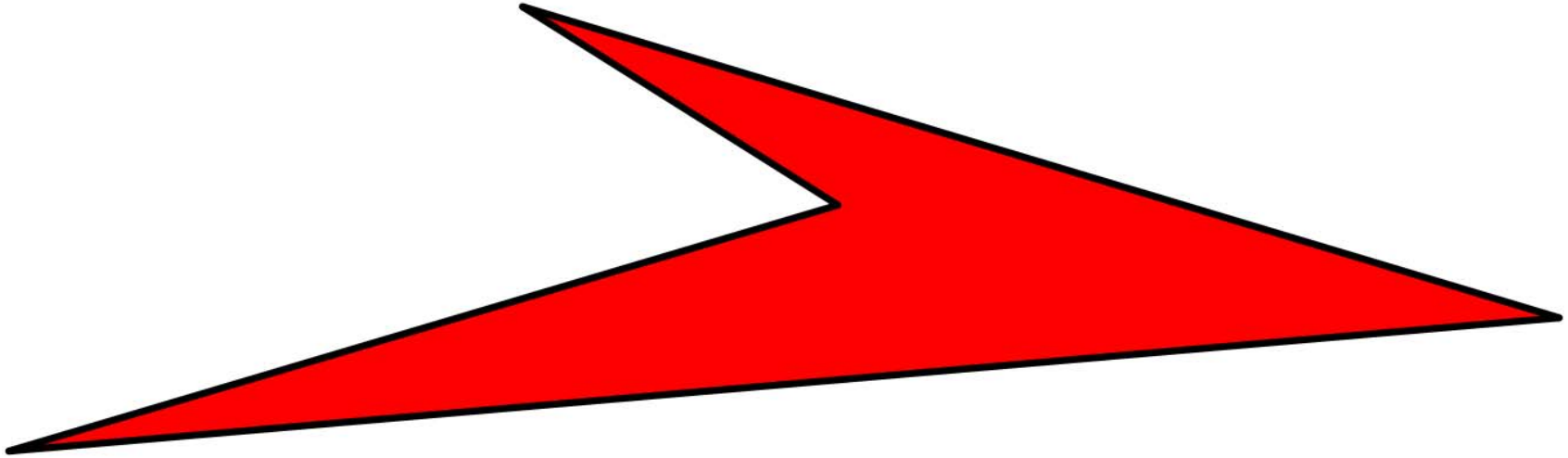

A: A Quadrilateral

B: Regular

C: It is red

(C) 2012 PrimaryClass.co.uk

Which is False?

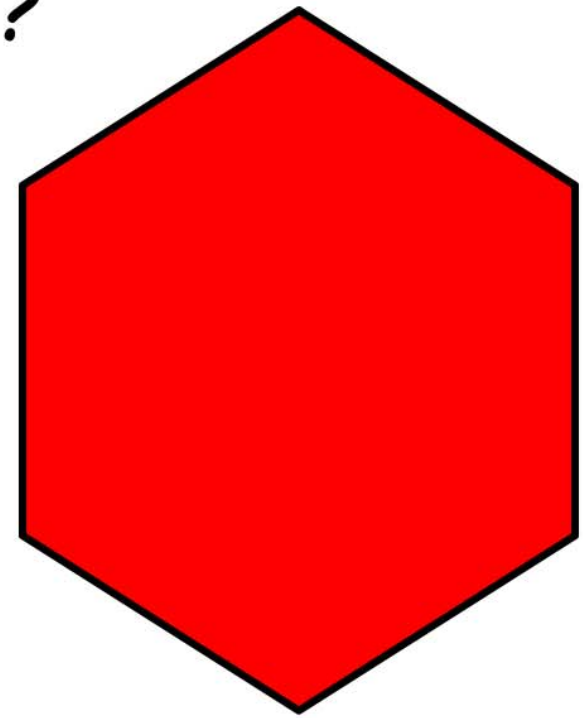

A: All angles are the same

B: Irregular

C: All sides are the same

(C) 2012 PrimaryClass.co.uk

Which is False?

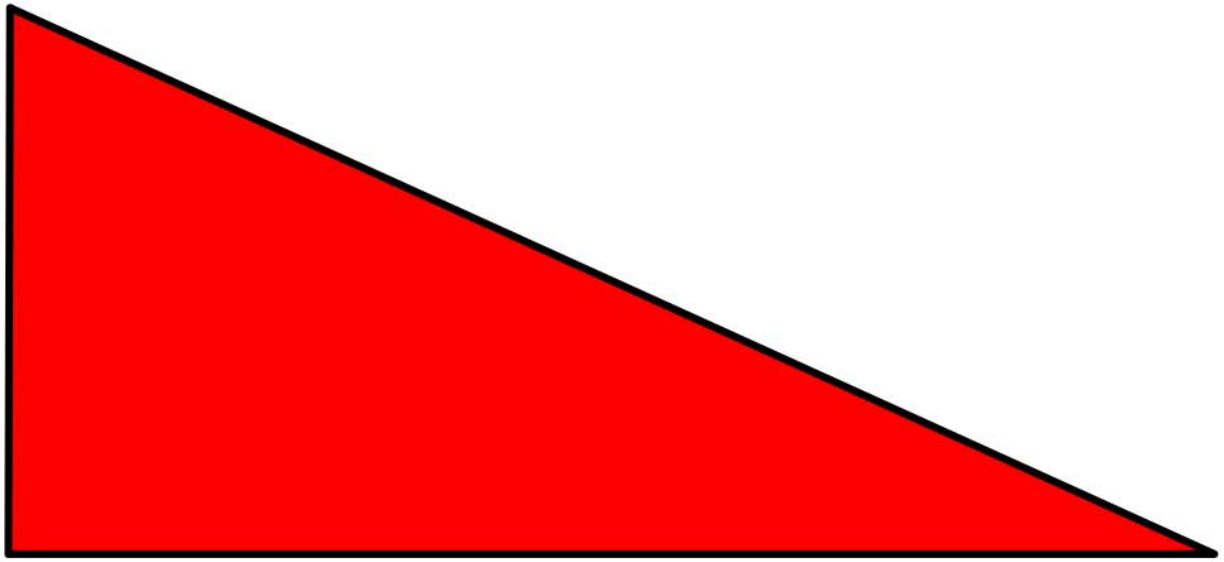

A: There is one right angle

B: It is irregular

C: It is an isosceles trianlge