(C) 2013 PrimaryClass.co.uk

To draw properties of shapes

Steps to Success:

1) I can think of 4 different properties of a 2d shape
2) I can guess what a shape is just be knowing its properties
3) I can describe a shape just by using its properties

(C) 2013 PrimaryClass.co.uk

Parallel lines:

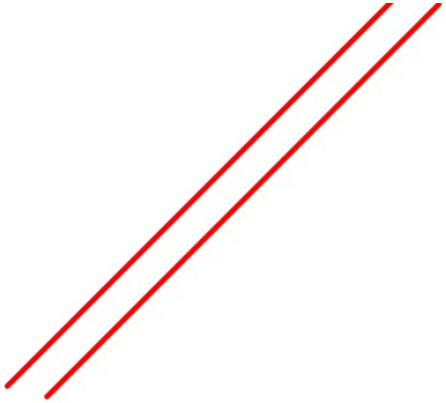

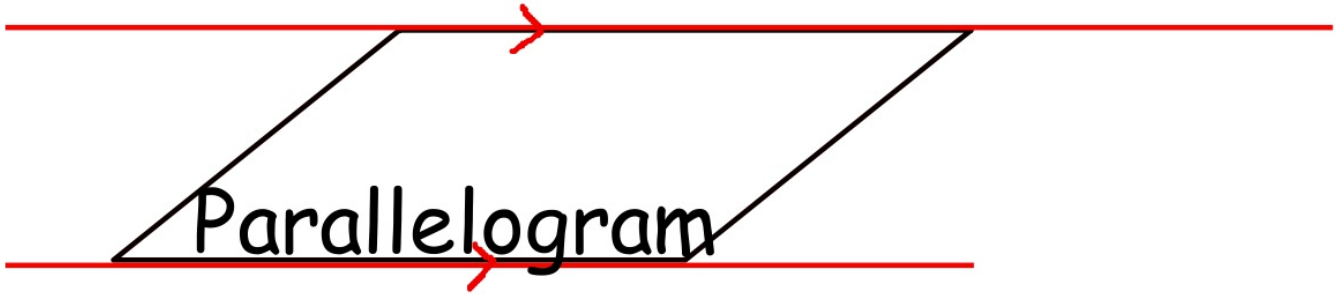

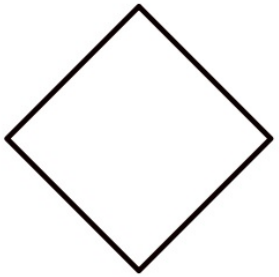

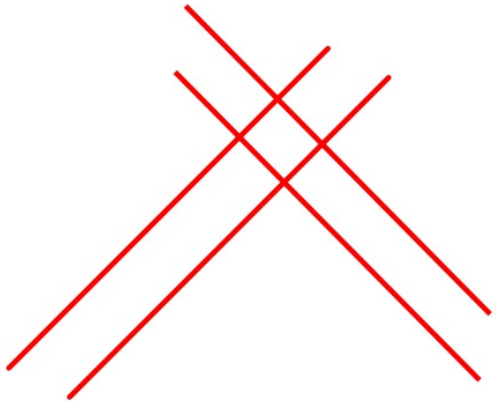

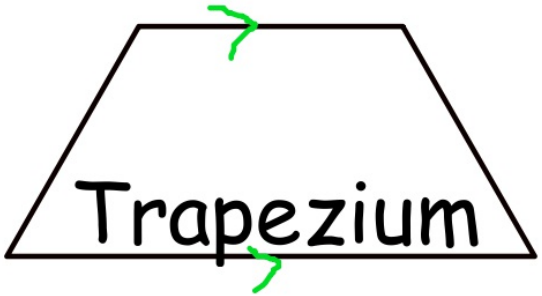

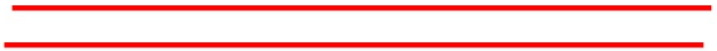

Lines that never meet

(C) 2013 PrimaryClass.co.uk

What shape am I thinking of?

parallel sides

vertex
(vertices)

angle

right angle

regular

edge
(side)

irregular

octagon

quadrilateral

pentagon

hexagon

triangle

isosceles

equilateral

right angled

scalene